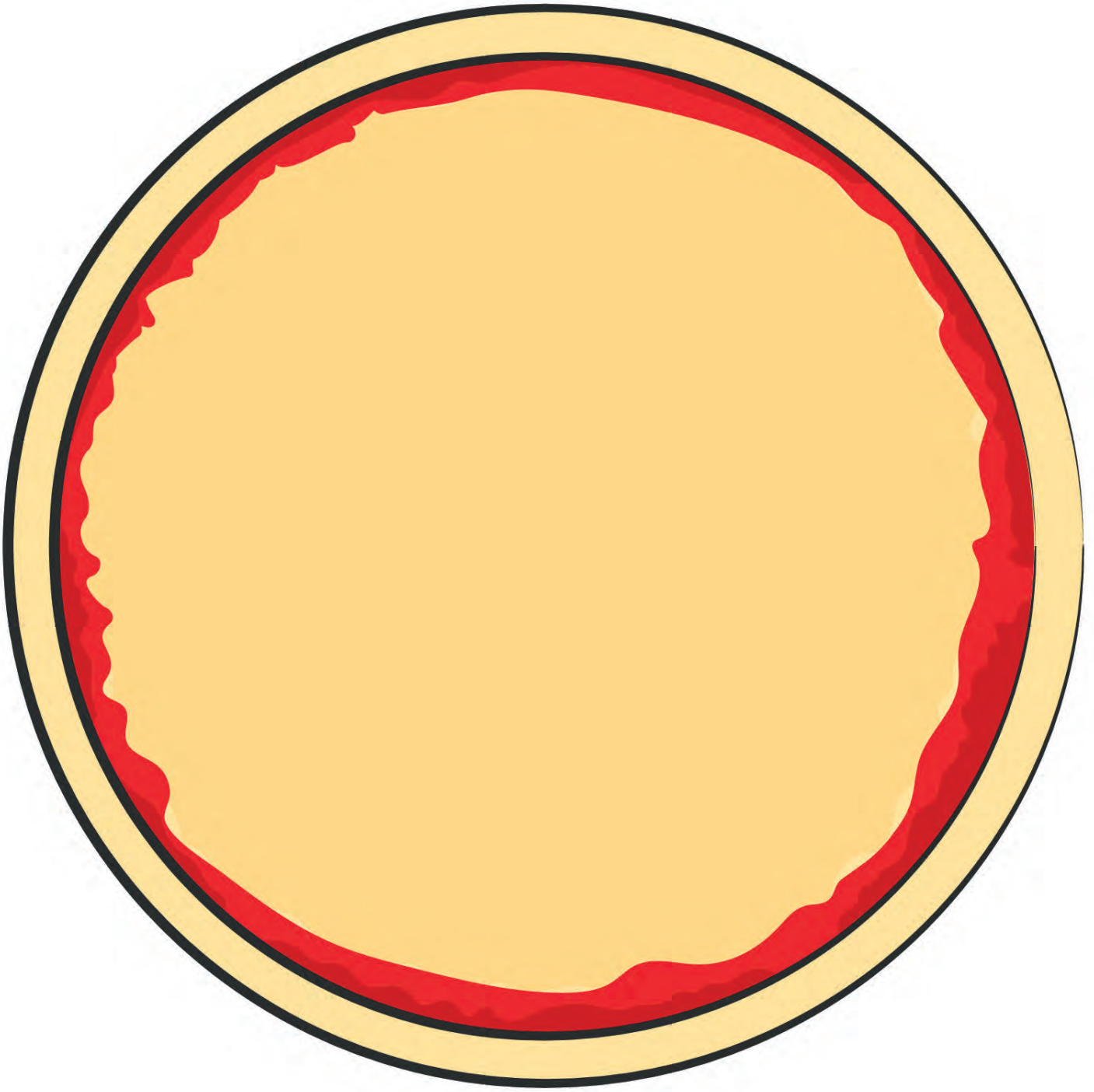

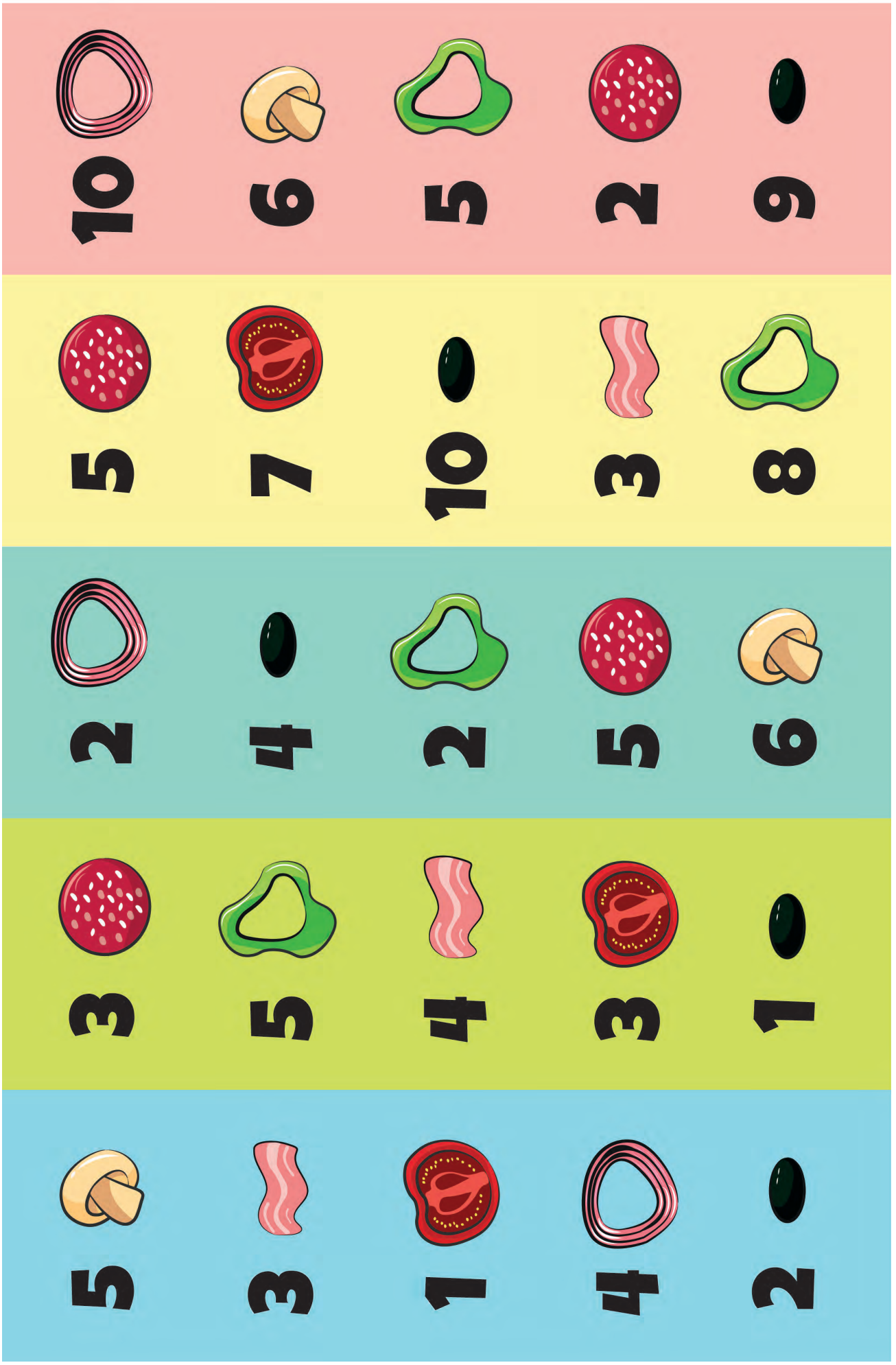
10
6
5
2
9
5
7
10
3
8
2
4
2
5
6
3
5
4
3
1
5
3
1
4
2

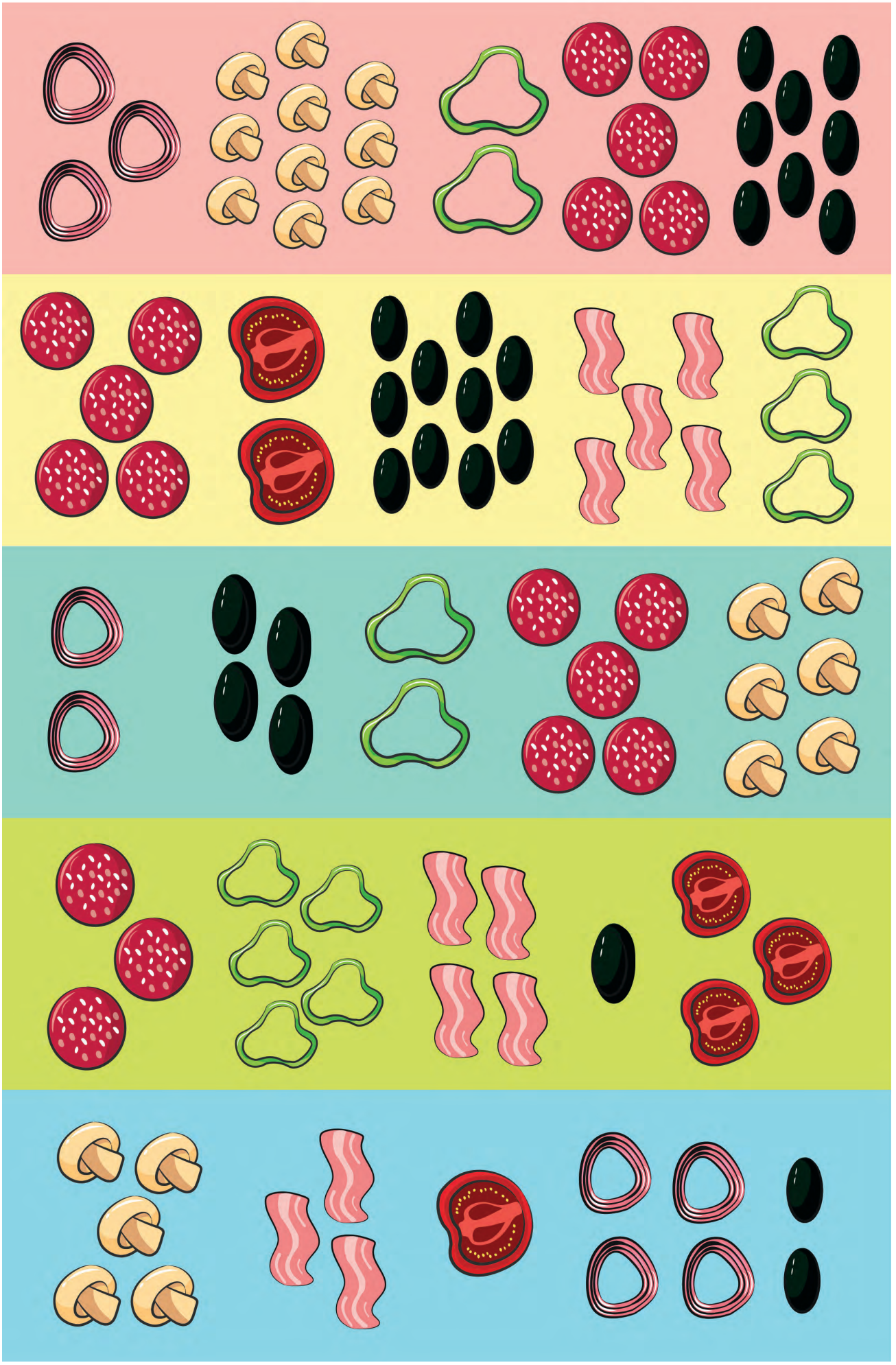

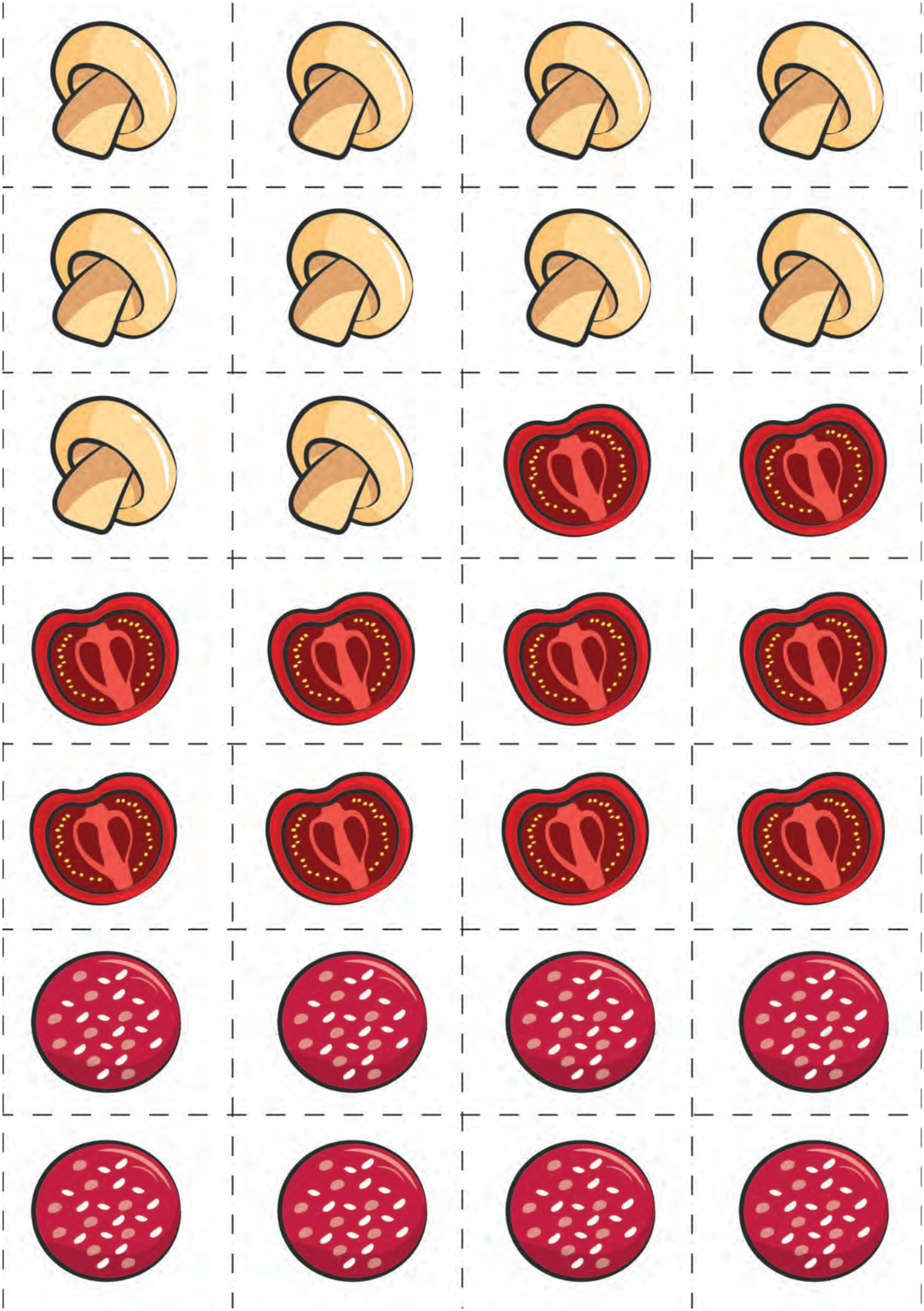

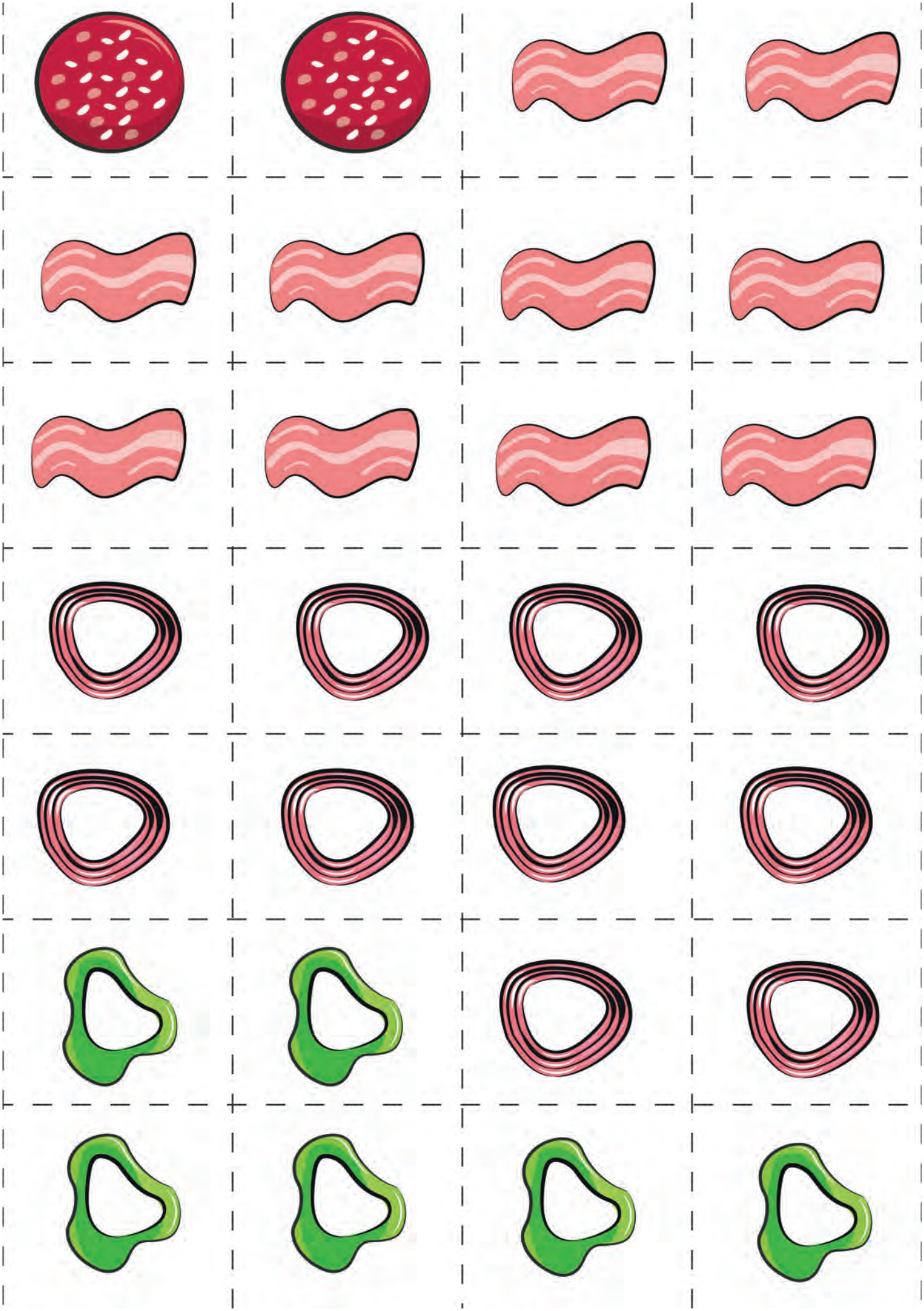

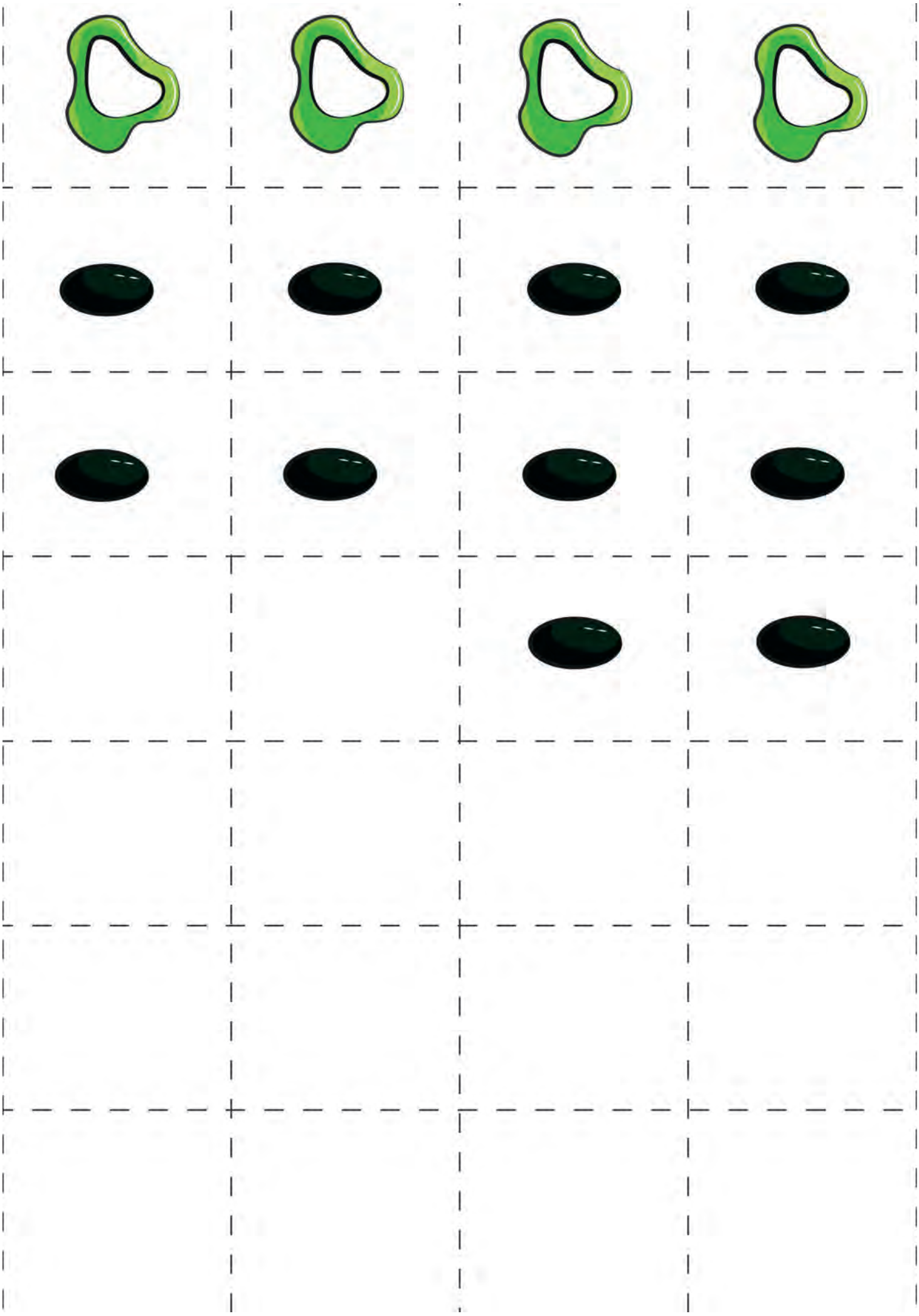

Βρες τη σωστή διαδρομή.

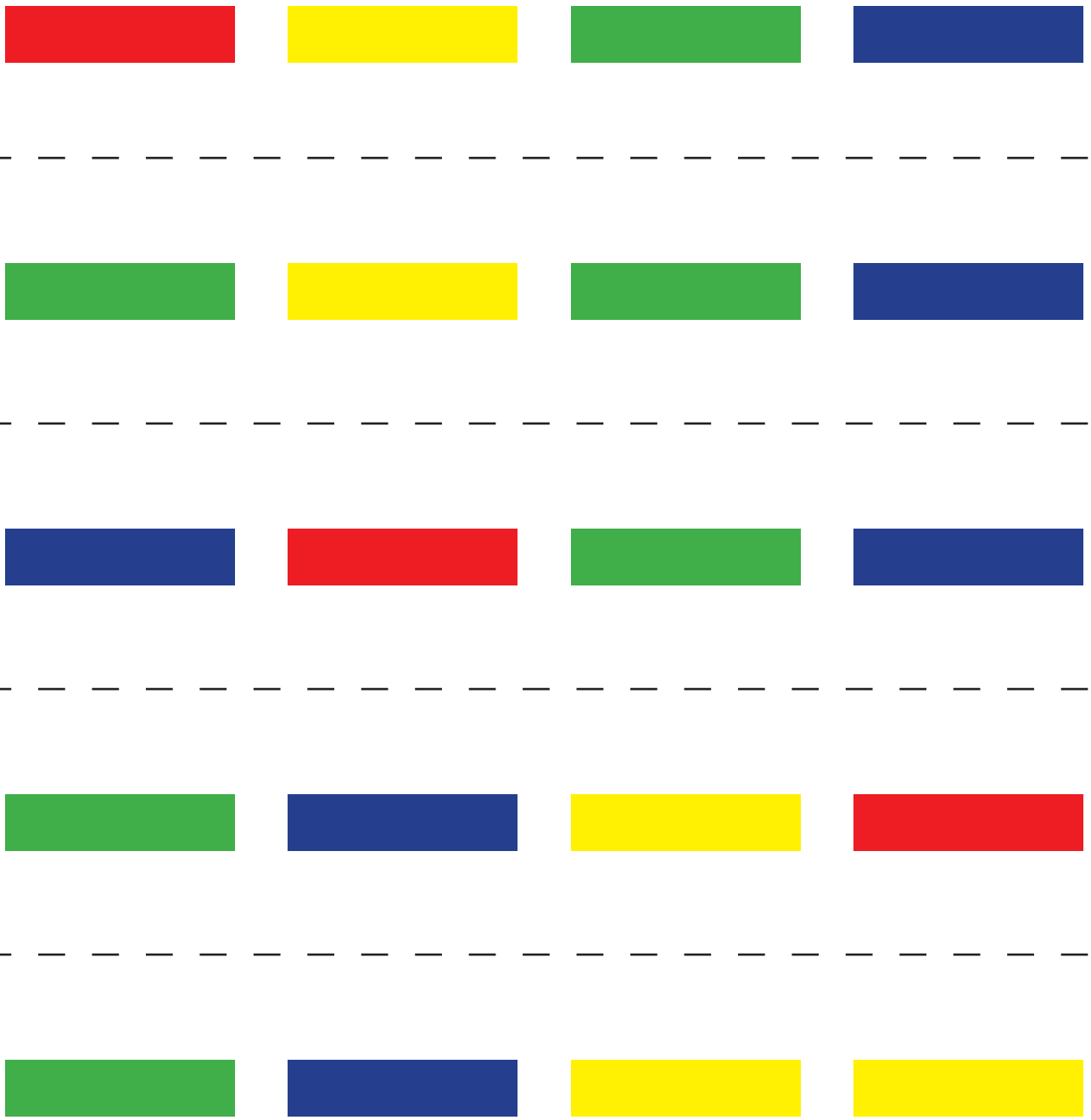